Decimal Towers

Part 1 One Decimal Place

Look at the number tower opposite. Each number in the tower is equal to the sum of the two numbers below it.

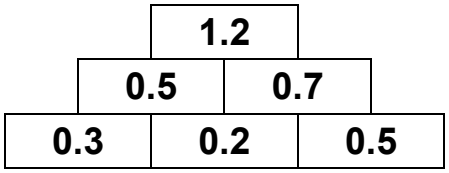

Complete the decimal number towers below in the same way.

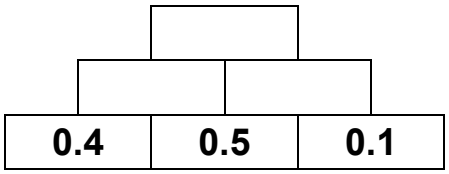

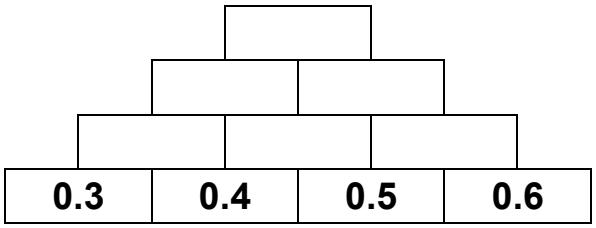

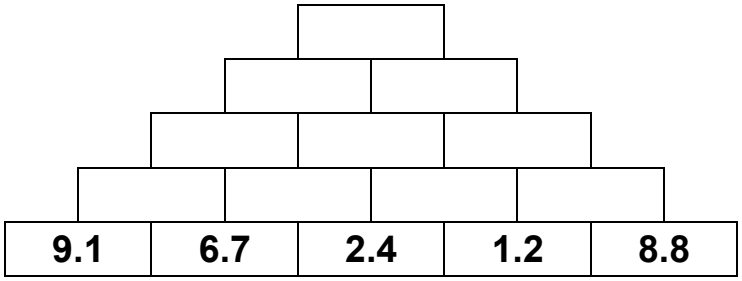

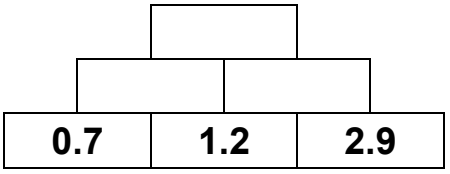

Part 2 Two Decimal Places

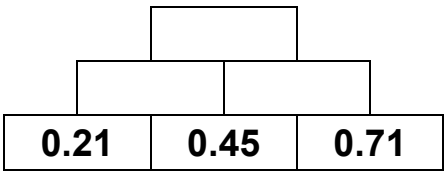

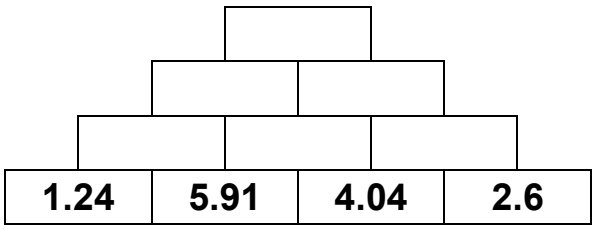

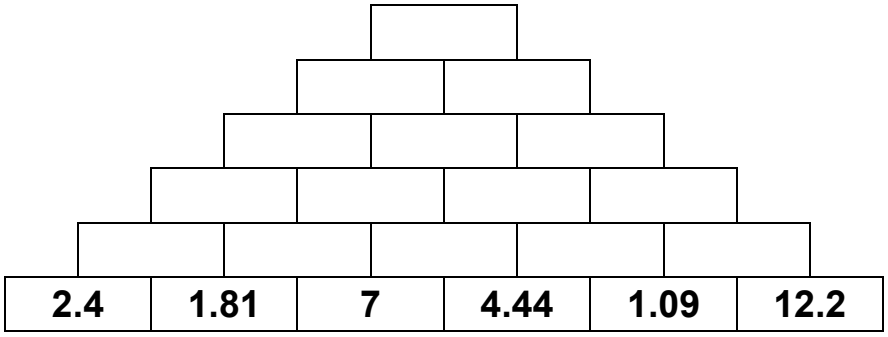

Complete the towers below. They use numbers with 2 decimal places.

© ORB Education Visit http://www.orbeducation.co.uk for the full, editable versions with solutions.